22565

23242

3 Hours / 70 Marks Seat No. | | | | | | | | |

Instructions :

(1) All Questions are *compulsory.*

(2) Illustrate your answers with neat sketches wherever necessary.

(3) Figures to the right indicate full marks.

(4) Assume suitable data, if necessary.

(5) Use of Non-programmable Electronic Pocket Calculator is permissible.

(6) Mobile Phone, Pager and any other Electronic Communication devices are not permissible in Examination Hall.

Marks

1. Attempt any FIVE of the following : 5 × 2 = 10

(a) Define "Chip thickness ratio".

(b) List any four tool material.

(c) Define the term "Fool Proofing".

(d) Define the term "Fixture".

(e) Define "Scrap Strip Layout".

(f) State meaning of "Bend Allowance".

(g) Define the term "Die Clearance".

2. Attempt any THREE of the following : 3 × 4 = 12

(a) Explain "Merchant Circle' with neat sketch.

(b) Enlist the properties of cutting tool material.

(c) Define Centre of pressure & state it's significance.

(d) Explain 3-2-1 principal of location with neat sketch.

3. Attempt any THREE of the following : 3 × 4 = 12

(a) Explain the following term :

(i) Shut height

(ii) Press tonnage

(b) Explain Template Jig with example.

(c) Differentiate between clamping & locating device. (any four points)

(d) Explain 'Spring back' in bending operation. State it's causes.

(e) Give the detailed classification of 'Press Tool'.

4. Attempt any TWO of the following : 2 × 6 = 12

(a) Explain term 'Degrees of Freedom'. State it's importance while selecting, locating & clamping devices.

(b) Explain with suitable sketch, "Tool Sharpening method for single point cutting tool".

(c) During machining of C-25 steel with 0 – 10 – 6 – 6 – 8 – 90 – 1 mm (ORS), shaped double carbide cutting tool, the following observations have been made :

depth of cut = 1.5 mm,

feed = 0.15 mm/rev,

speed = 120 m/min,

tangential cutting force = 1600 N,

feed thrust force = 850 N,

chip thickness = 0.30 mm

Calculate :

(i) Shear force

(ii) Normal force at shear plane

(iii) Friction force

5. Attempt any TWO of the following : 2 × 6 = 12

(a)

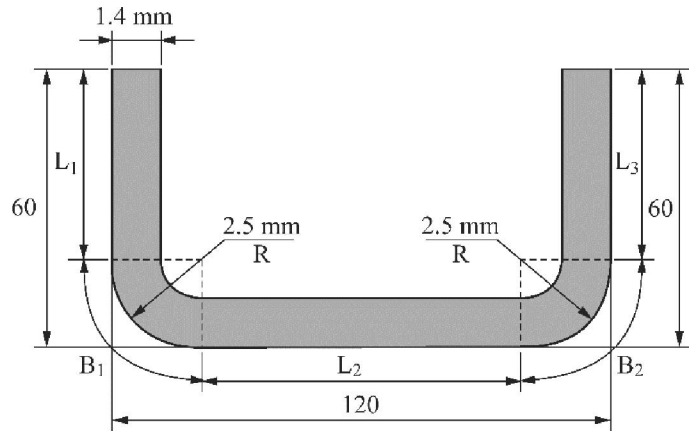

Fig. 1

Determine the developed length for part given in Figure 1. Take K = t/3.

(b)

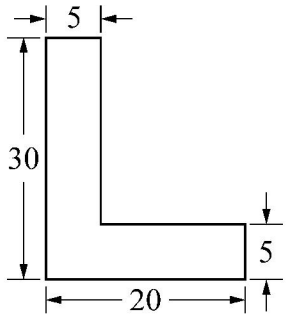

Calculate the centre of pressure for following blanked shape shown in Figure 2.

All dimensions are in cm.

Fig. 2

(c) Compare Jigs & Fixtures (any six points).

6. Attempt any TWO of the following : 2 × 6 = 12

(a)

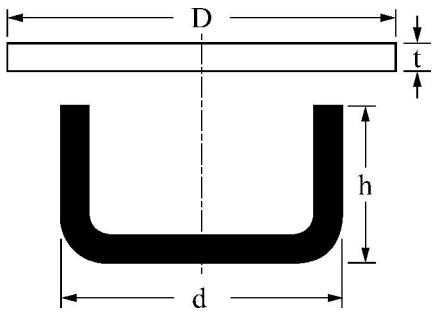

Fig. 3

The Figure 3 given below shows a cup to be drawn.

– Shell diameter d = 120 mm,

– Radius of bottom inner corner of shell r = 4.0 mm,

– Height of cup h = 100 mm

Neglect trimming of blank.

Determine :

(i) Diameter of blank

(ii) Percentage reduction

(iii) Number of draws

(b) Explain with neat sketch the construction of jig for drilling four equispaced through radial holes in a ring.

(c) Draw the general assembly sketch of 'Progressive Die' showing all the components.